Scheme –I

Sample Question Paper

Program Name : **Diploma in Medical Electronics**
Program Code : **MU**
Semester : **Fifth**
Course Title : **Therapeutic Equipment**
Marks : **70**

22546

Time: 3 Hrs.

Instructions:
(1) All questions are compulsory.
(2) Illustrate your answers with neat sketches wherever necessary.
(3) Figures to the right indicate full marks.
(4) Assume suitable data if necessary.
(5) Preferably, write the answers in sequential order.

Q.1) Attempt any FIVE of the following. 10 Marks

a) State the therapeutic uses of UV.
b) State working principle of SWD with neat diagram.
c) Give concept of cold therapy.
d) State different methods of cutting and coagulations of ESU.
e) List any four technical specifications of Nerve muscle stimulator.
f) Suggest application techniques of ultrasound therapy for the following i) Injured Body Part ii) For irregular surface.
g) Define microshoack and macroshock.

Q.2) Attempt any THREE of the following. 12 Marks

a) Draw neat diagram of He-NE LASER tube and give its any two applications.
b) Describe any physiological effects of ultrasound.
c) Differentiate between ultrasound and SWD on the basis of i) Working Principle ii) frequency iii) Application techniques iv) Applications.
d) Describe effects of electric current on human tissues of ESU.

Q.3) Attempt any THREE of the following. 12 Marks

a) Describe physiological effects of electric current on human body with their current ranges.
b) State need of traction unit and draw its block diagram.
c) Differentiate between luminous and non-luminous IR generator (any four points).
d)

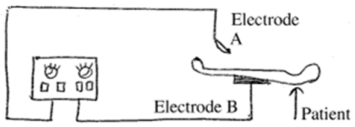

Fig.A

Q.4) Attempt any THREE of the following. 12 Marks

Identify given below Fig A. Mention names of electrodes at position A and B.

a) List and explain any four properties of LASER.

b) Define the term maintenance and list steps for maintenance of ESU.

c) Describe patient safety in ESU Unit.

d) Define leakage current and draw diagram to measure leakage current through equipment.

e) Describe methods of accident prevention in hospital environment.

Q.5) Attempt any TWO of the following. 12 Marks

a) Suggest therapies for the Treatment of following problems i) Acne ii) Muscle spasm iii) Retinal coagulation iv) Lumber pain v) Tissue Healing vi) Cataract surgery

b)

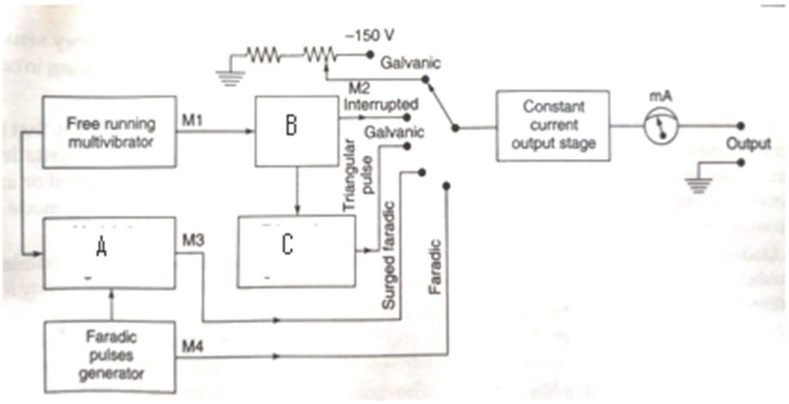

Identify missing blocks and State their functions.

c)

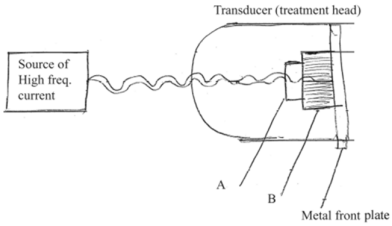

Figure B

Q.6) Attempt any TWO of the following. 12 Marks

Identify the Figure B.Name the parts A and B also State their functions.

a)

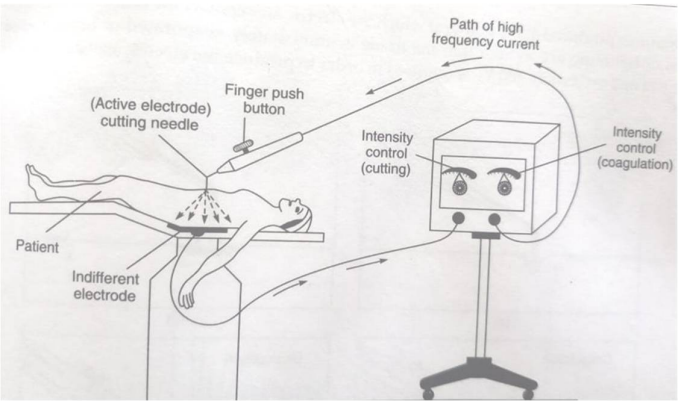

Identify the given Figure and give its working principle. Also list any four technical specifications of it.

b) State and explain applications techniques of SWD with neat diagram.

c) Draw different current waveforms used for nerve and muscle stimulation also write their applications of each.

Scheme –I

Sample Test Paper - I

Program Name : **Diploma in Medical Electronics**
Program Code : **MU**
Semester : **Fifth**
Course Title : **Therapeutic Equipment**
Marks : **20**

22546

Time: 1 Hour

Instructions:
(1) All questions are compulsory.
(2) Illustrate your answers with neat sketches wherever necessary.
(3) Figures to the right indicate full marks.
(4) Assume suitable data if necessary.
(5) Preferably, write the answers in sequential order.

Q.1 Attempt any FOUR. **08 Marks**

a) State the therapeutic uses of IR.
b) State any four properties of LASER.
c) List any four technical specifications of ultrasound.
d) List any two possible faults that can be occurred in SWD machine.
e) Draw neat labelled diagram of Ultrasound therapy transducer.
f) State the types of CPM and give the different condition when CPM is applied (any 2 condition)

Q.2 Attempt any THREE. **12 Marks**

a) Differentiate between UV and IR Radiations On the basis of any four points.
b) Name the application technique of SWD for following i) for treatment of elbow joint Pain. ii) For treatment of knee joint Pain. Explain any one technique with neat diagram.
c) Draw the block diagram of ultrasound therapy machine and state function of each block.
d) State: 1) Thermal 2) Mechanical 3) Chemical 4) Biological Effects of ultrasonic waves on tissues. Also enlist any two application of ultrasound.
e) Compare He-Ne LASER and Semiconductor LASER on the basis of any four points.

Scheme –I

Sample Test Paper - II

Program Name : **Diploma in Medical Electronics**
Program Code : **MU**
Semester : **Fifth**
Course Title : **Therapeutic Equipment**
Marks : **20**

22546

Time: 1 Hour

Instructions:
(1) All questions are compulsory.
(2) Illustrate your answers with neat sketches wherever necessary.
(3) Figures to the right indicate full marks.
(4) Assume suitable data if necessary.
(5) Preferably, write the answers in sequential order.

Q.1 Attempt any FOUR. **08 Marks**

a) List any four application techniques of cold therapy.
b) Draw a labeled diagram of solid-state cautery machine
c) Write any four safety precautions while handling ESU.
d) List any four technical specifications of Nerve muscle stimulator.
e) Give contraindications of Cold Therapy.
f) Describe the concept of electro static discharge(ESD)

Q.2 Attempt any THREE. **12 Marks**

a) Give the significance of following electro-surgery techniques with neat waveform 1) Electrotomy 2) Fulguration 3) Coagulation 4) Desiccation..
b) Differentiate between micro and macro shock on following points: 1) Definition 2) Exact ranges 3) Causes 4) Effect on patient.
c) Draw and explain four different types of current waveforms used for nerve muscle stimulation.
d) Draw different types of cutting and coagulation electrodes ESU and state their applications.
e) State the modes of ESU and differentiate between them.